Estudo de Horas

1-)

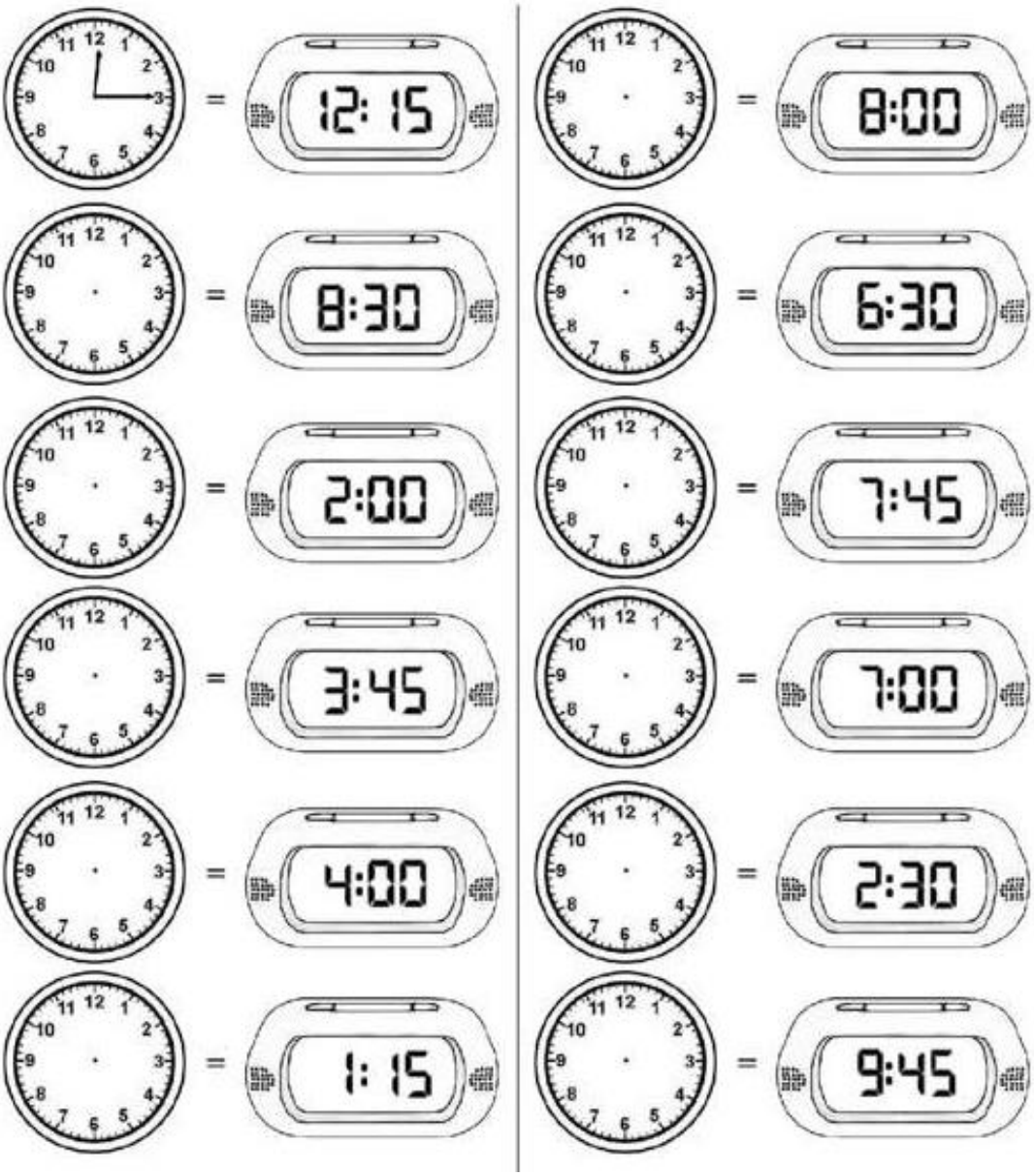

De acordo com o relógio digital marque as horas no relógio de ponteiro:

Aluno(a): _____ Data: _____

Prof.ª Aline MATEMÁTICA/4º ano

Estudo de Horas

2-)

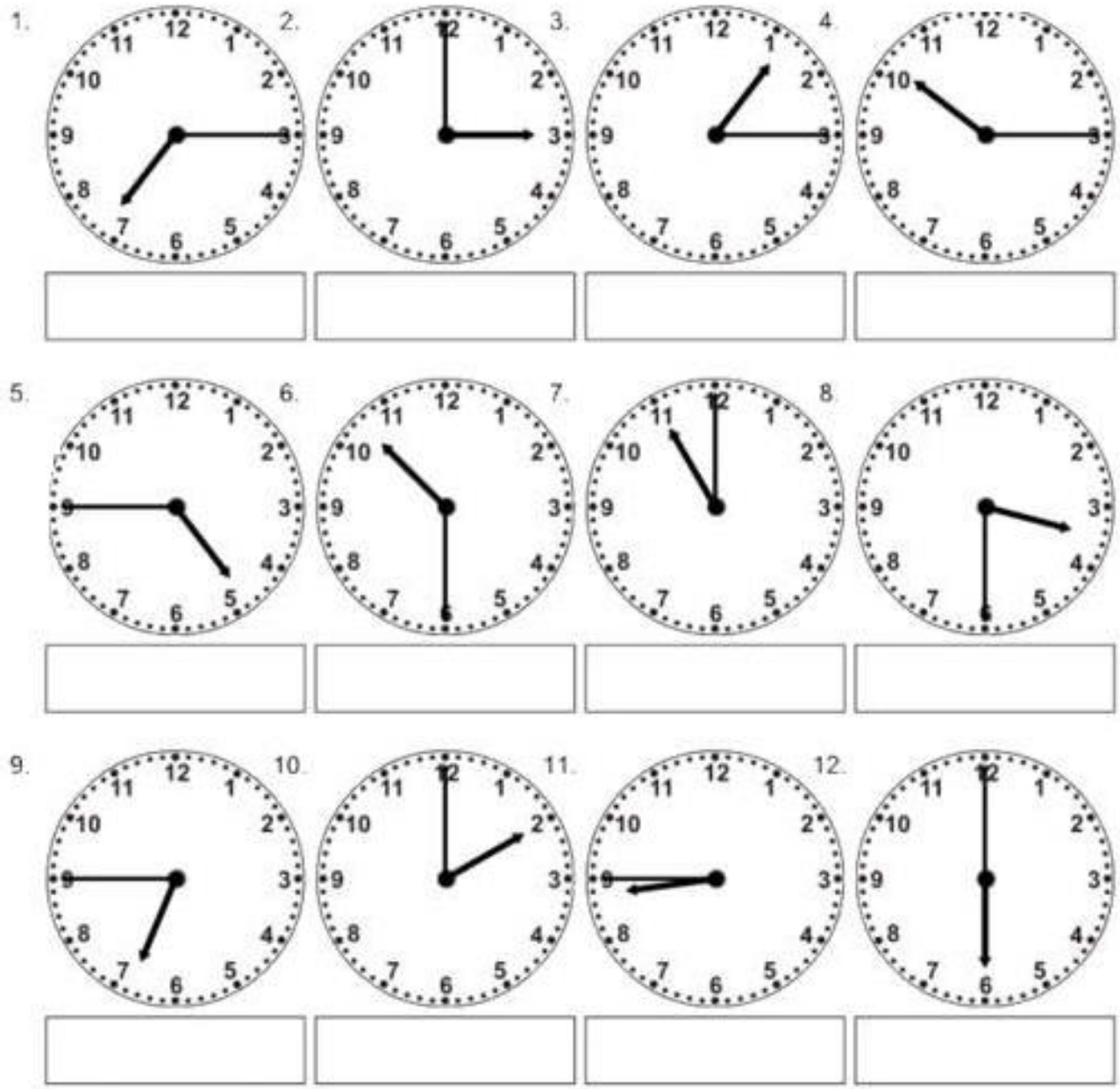

Escreva as horas representadas em cada um dos relógios:

Aluno(a): _____ Data: _____

Prof.ª Aline MATEMÁTICA/4º ano